KENDRIYA VIDYALAYA , GANDHIGRAM, DINDIGUL

NOTES

CLASS: III SUB: MATHEMATICS TOPIC: WHERE TO LOOK FROM

I. TYPES OF VIEWS:

In this chapter we will learn two types of views,They are:

i.) Top view

ii.) Side view

II. Draw the views for the following objects:

1. Table:

i.

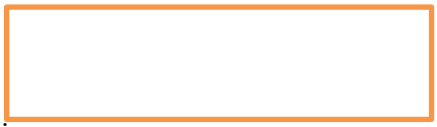

) Top view:

ii.

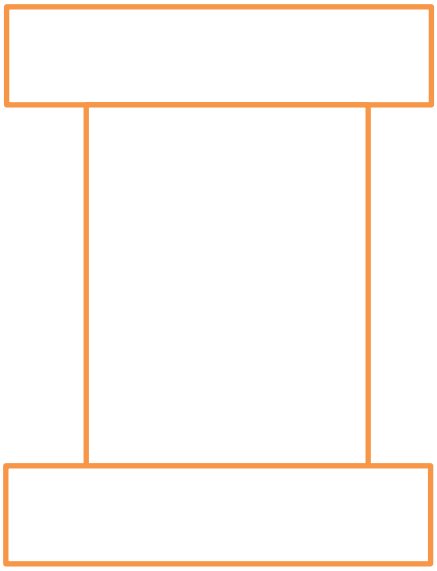

) Side view:

2. Pencil:

i.

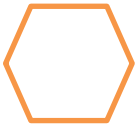

) Top view:

ii.

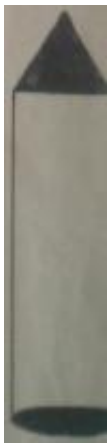

) Side view:

3.) Water bottle:

i.

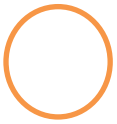

) Top view:

iii.

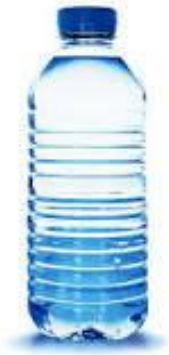

) Side view:

4.) Note book:

i.)

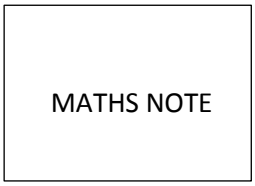

iii.

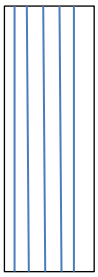

) Side view:

III. Identify the views:

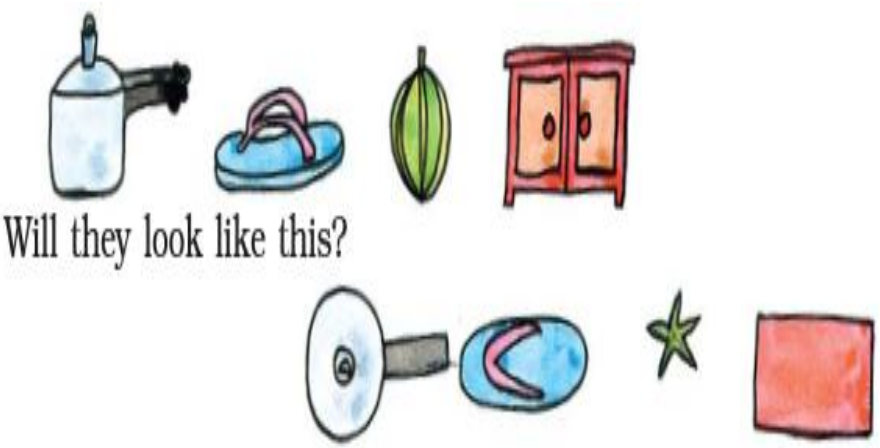

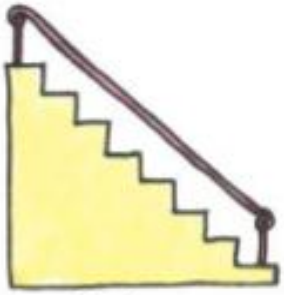

Staircase

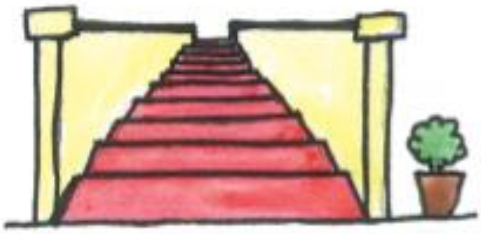

Staircase

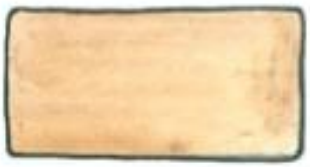

Table

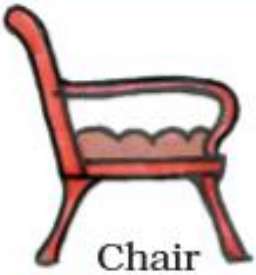

Chair

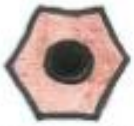

Pencil

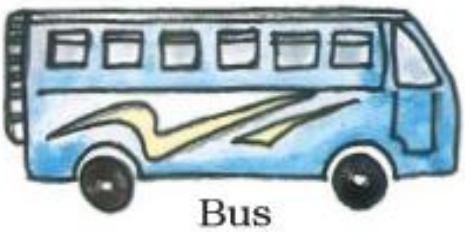

Bus

IV. RANGOLI:

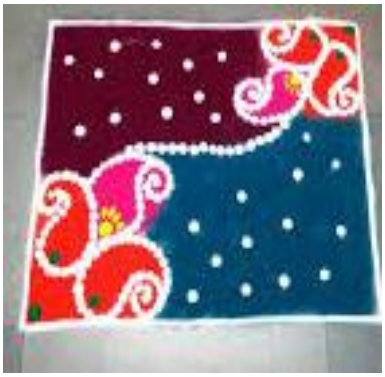

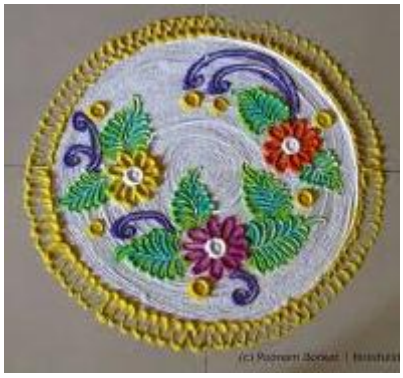

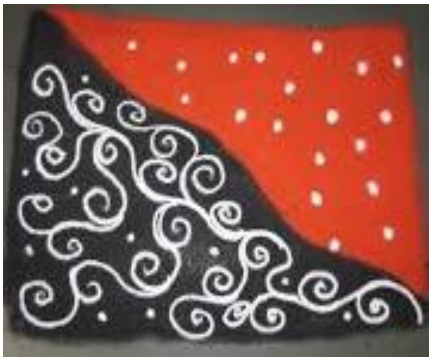

V. MAKE OTHER HALF:

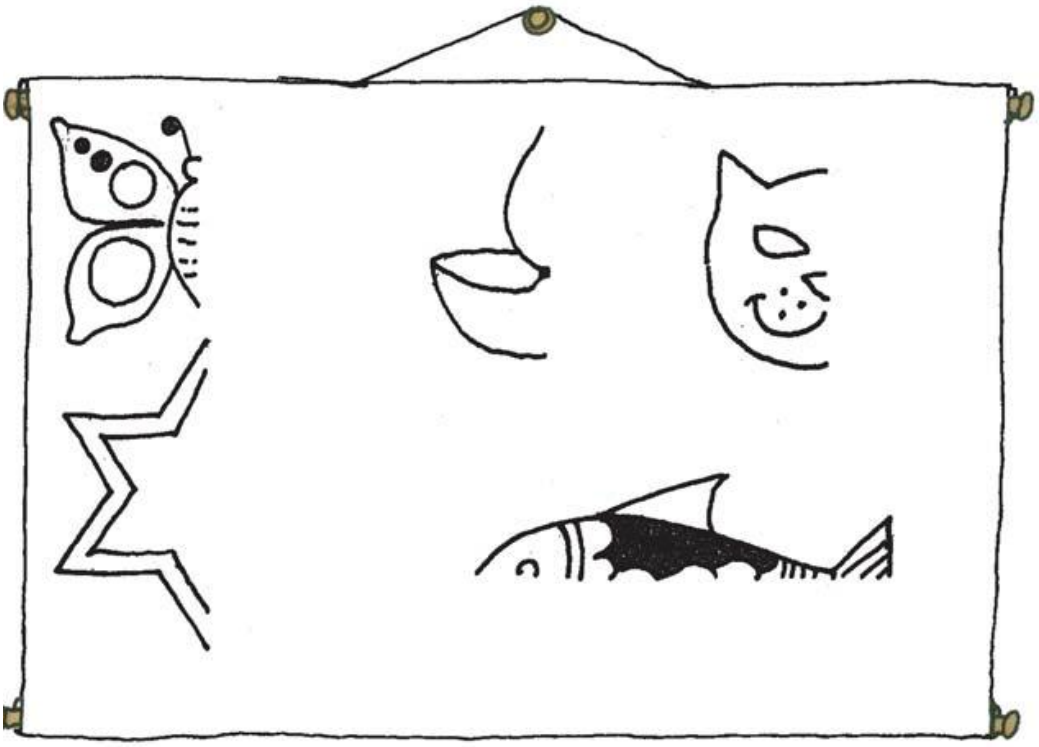

VI.

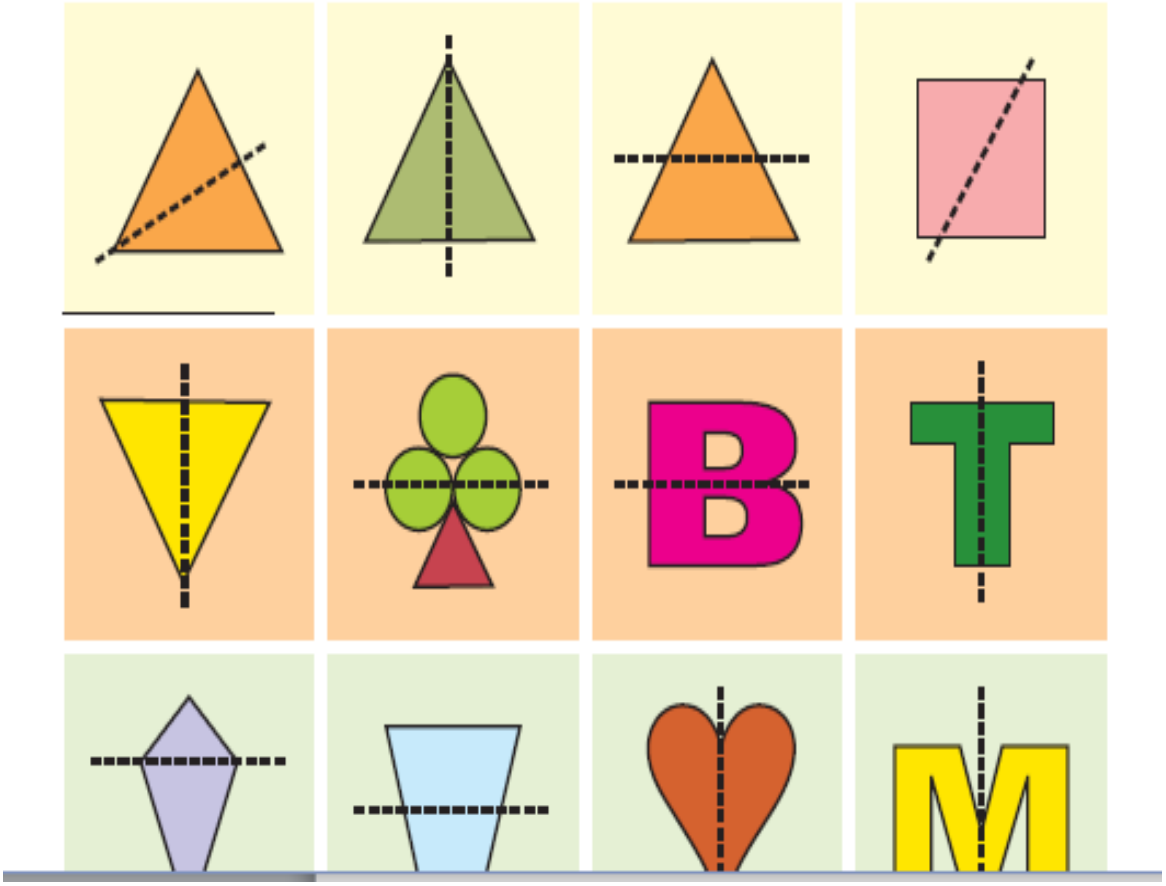

MIRROR HALVES:

Look at the pictures given below. Does the dotted line divide each picture into two similar mirror halves?

VII. GUESS THE WORD AND THE LEETER:

1.) 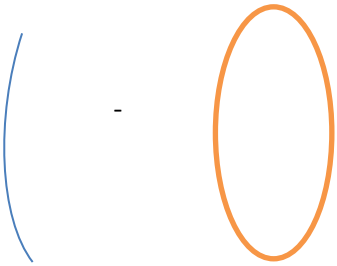

2.) 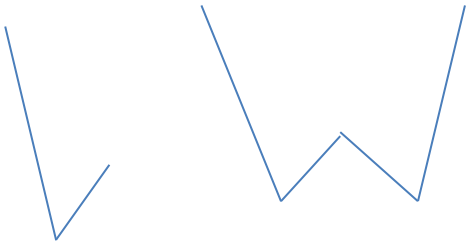

3.) 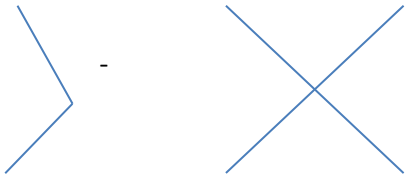

4.) 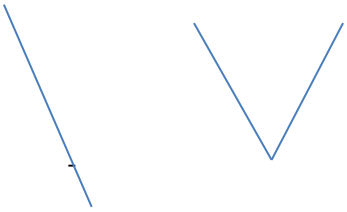

5.) 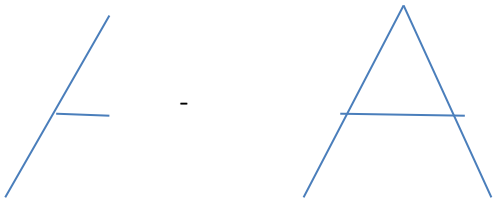

6.) 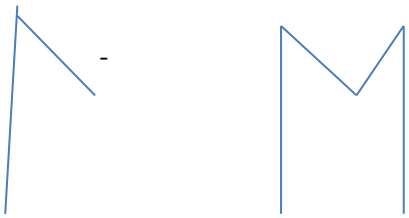

7.) 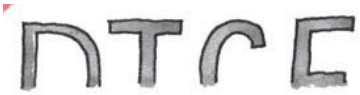

- DICE

8.) 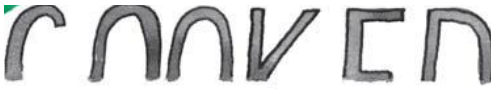 - COOKED

9.)

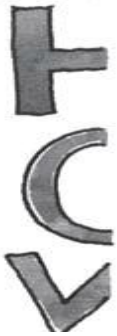 - HOW

10.)

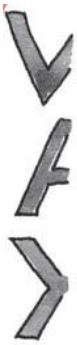 - WAX