KENDRIYA VIDYALAYA, GANDHIGRAM, DINDIGUL

Worksheet

Name: **Class: II-** **Subject: Maths**

Topic : Counting in groups

I) Write the number names for the following:

58 – **11 –**

12 – **40 –**

63 – **116 –**

101 – **126 –**

189 – **176 –**

II)

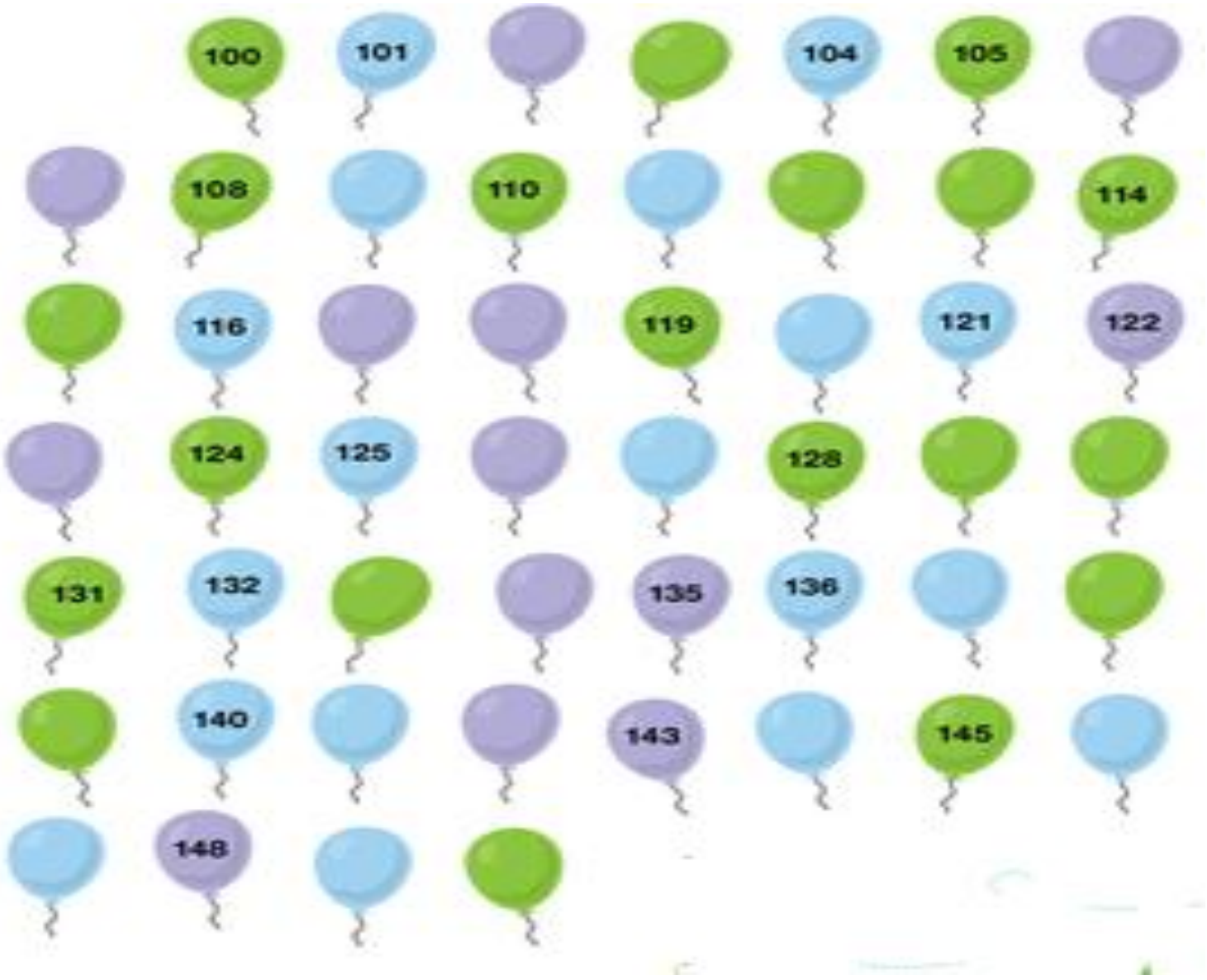

Fill in the missing numbers from 101 - 150

III)

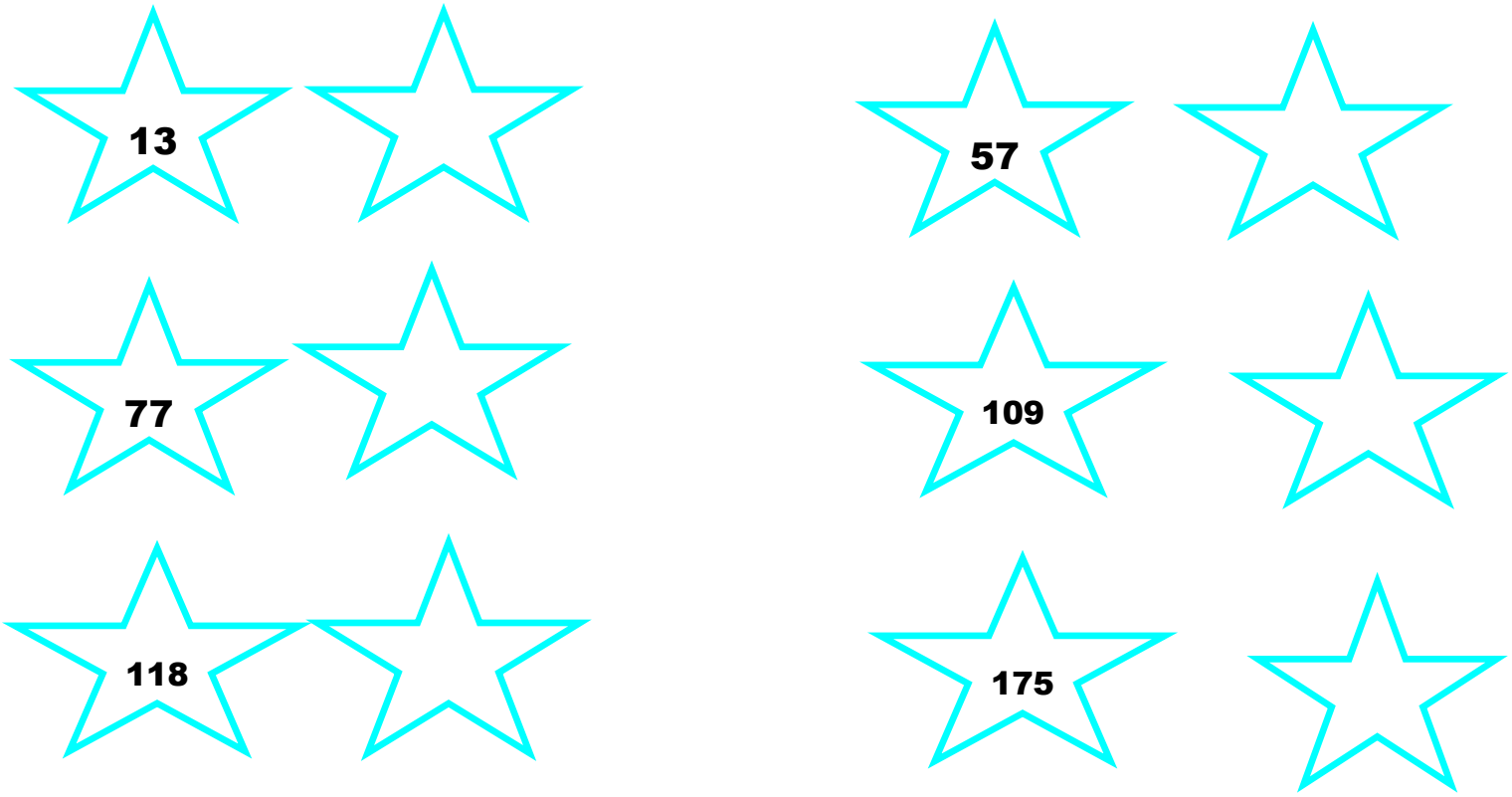

Write the numbers that comes after:

IV)

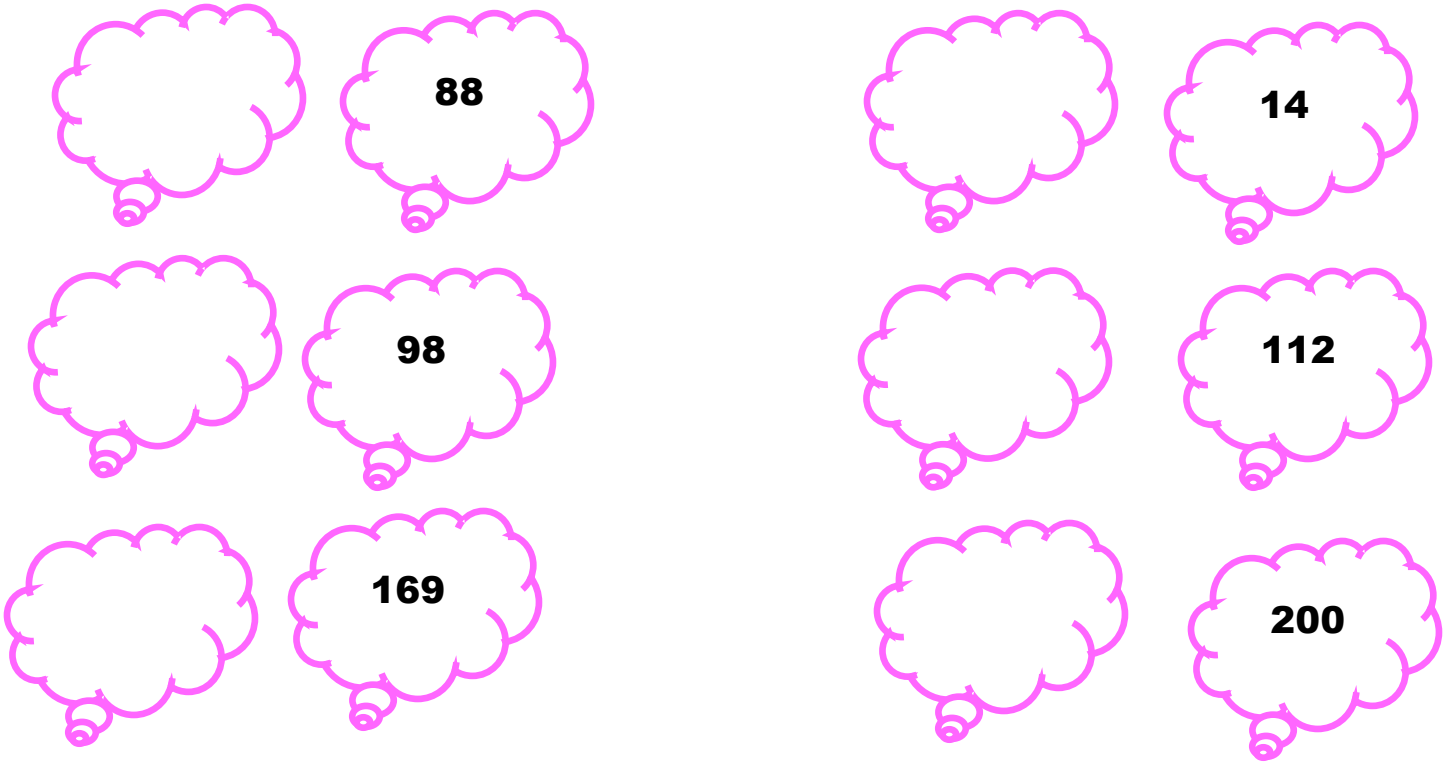

Write the numbers that comes before:

V) Write the numbers that comes in between:

34		36	153		155
67		69	109		111
91		93	148		150

VI)

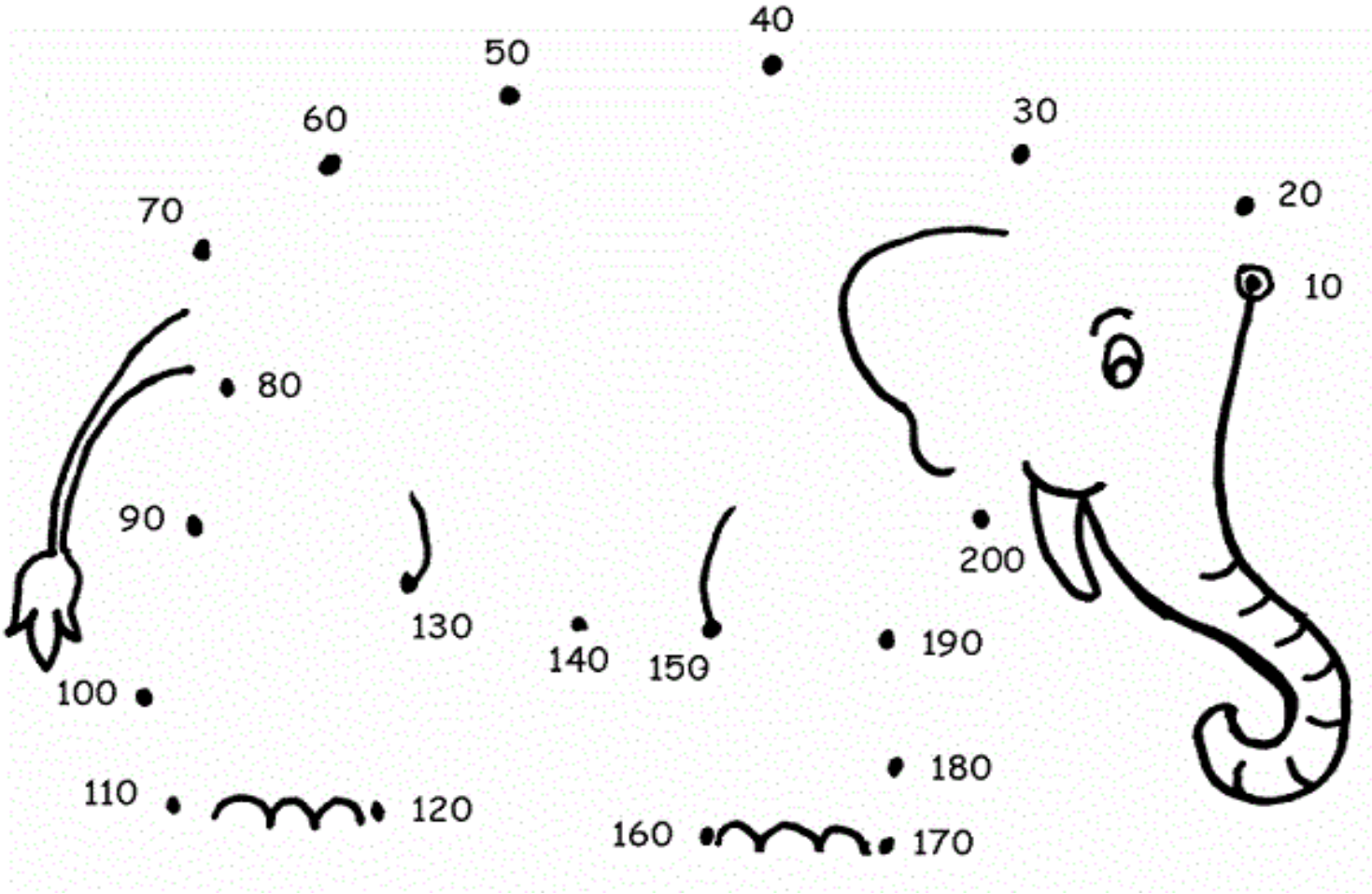

Join the dots to find my name and colour me:

Name of this animal:

VII) Write the following numbers in ascending order:

45 9 23 14 76 _____

22 4 81 44 53 _____

36 28 13 59 61 _____

51 66 83 49 70 _____

VIII) Write the following numbers in descending order:

15 29 9 48 61 _____

36 8 21 19 78 _____

63 24 49 55 90 _____

18 50 77 26 2 _____

89 24 96 31 11 _____

Topic: What is long, What is round?

I)

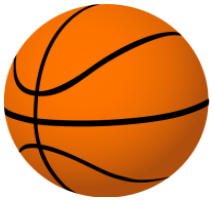

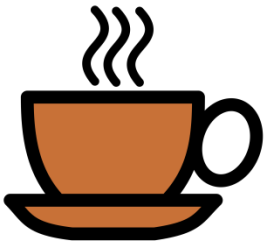

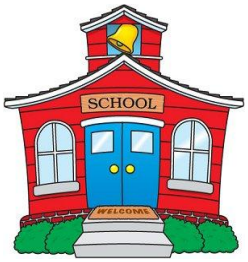

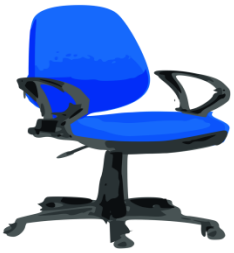

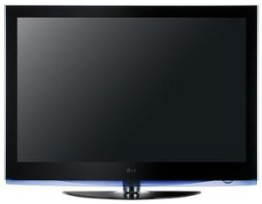

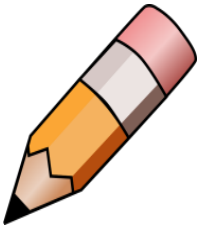

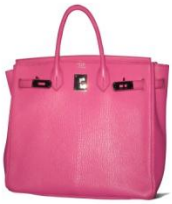

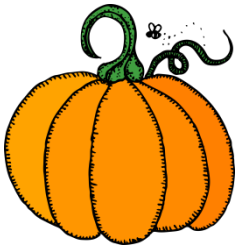

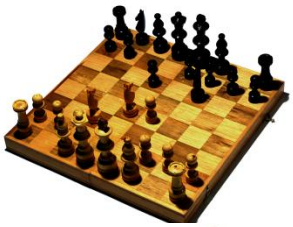

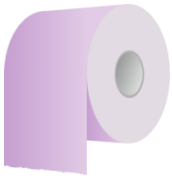

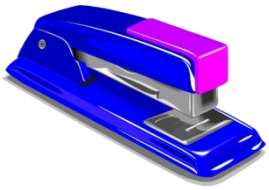

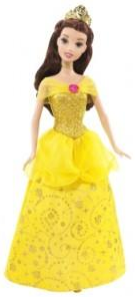

Write R for roll objects:

II)

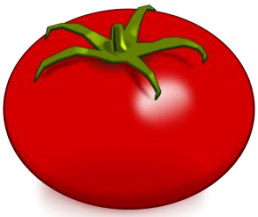

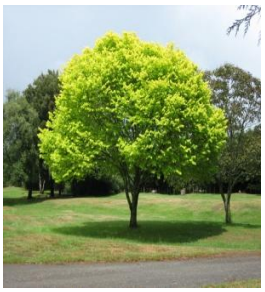

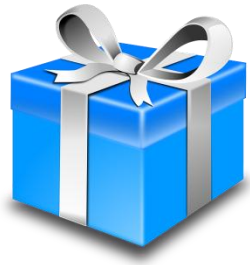

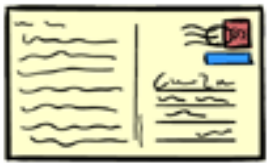

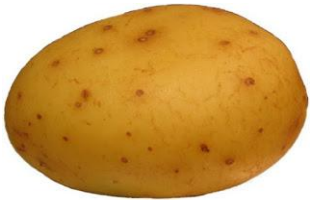

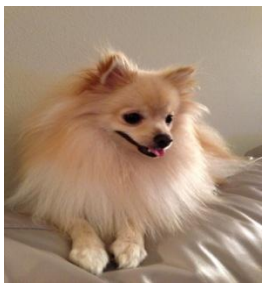

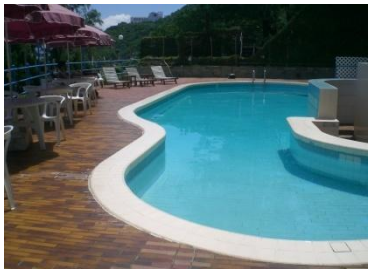

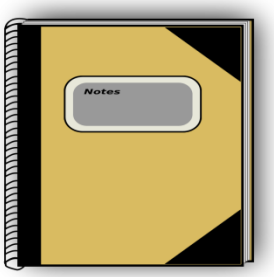

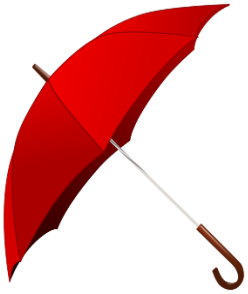

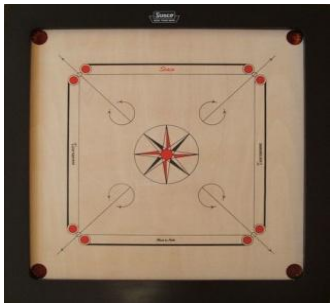

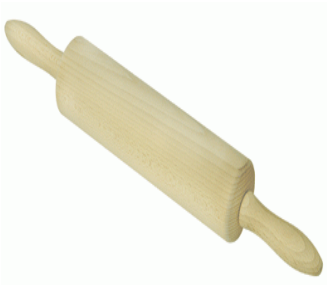

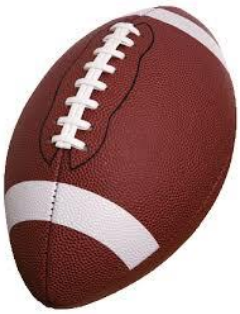

Write S for slide objects:

III) Draw 4 objects that roll and slide:

IV) Name the shape of the given objects:

1)

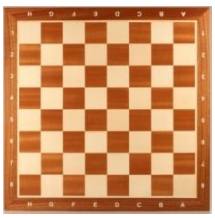

Shape: _____

Corners: _____

Sides: _____

2)

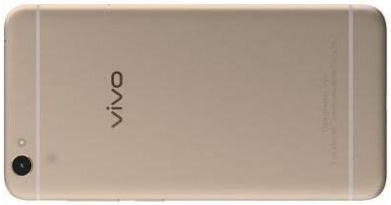

Shape: _____

Corners: _____

Sides: _____

3)

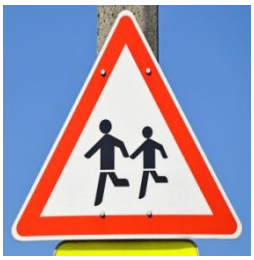

Shape: _____

Corners: _____

Sides: _____

4)

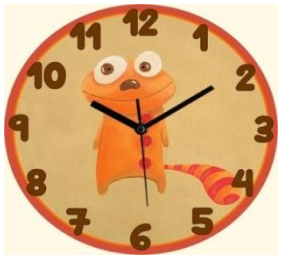

Shape: _____

Corners: _____

Sides: _____